Determine which letter best answer the question.

1) Which 10 × 10 grid is shaded to represent the decimal number that, when added to 0.76, results in a total of 1.00?

A 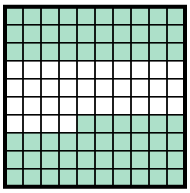 B 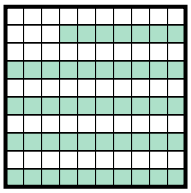 C 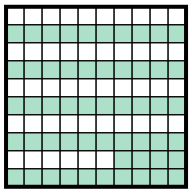 D 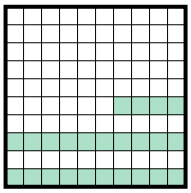

2) Which 10 × 1 grid is shaded to represent the decimal number that, when added to 0.5, results in a total of 1.00?

A 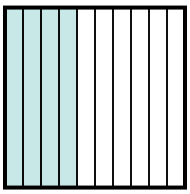 B 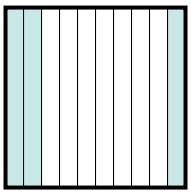 C 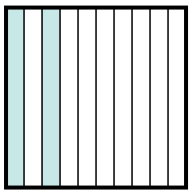 D 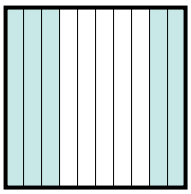

3) Which 10 × 1 grid is shaded to represent the decimal number that, when added to 0.1, results in a total of 1.00?

A 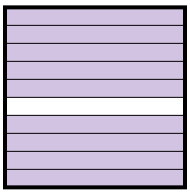 B 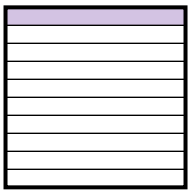 C 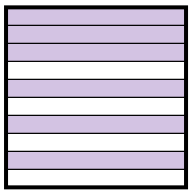 D 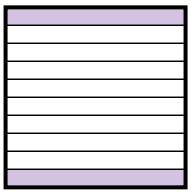

4) Which 10 × 10 grid is shaded to represent the decimal number that, when added to 0.63, results in a total of 1.00?

A 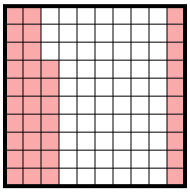 B 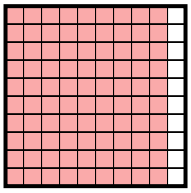 C 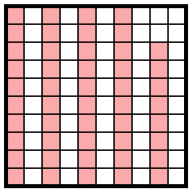 D 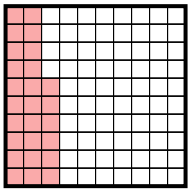

5) Which 10 × 1 grid is shaded to represent the decimal number that, when added to 0.3, results in a total of 1.00?

A 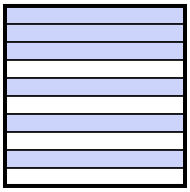 B 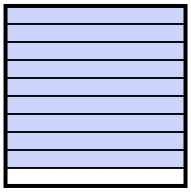 C 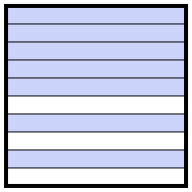 D 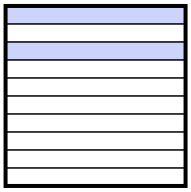

6) Which 10 × 10 grid is shaded to represent the decimal number that, when added to 0.75, results in a total of 1.00?

A 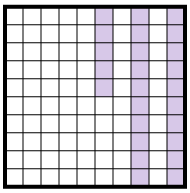 B 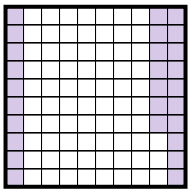 C 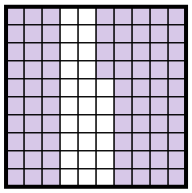 D 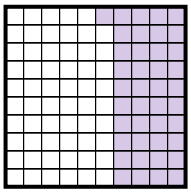

Answers

1. _____
2. _____
3. _____
4. _____
5. _____
6. _____

1-6	83	67	50	33	17	0

Name: **Answer Key**

Determine which letter best answer the question.

1) Which 10 × 10 grid is shaded to represent the decimal number that, when added to 0.76, results in a total of 1.00?

A 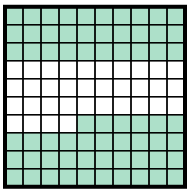 B 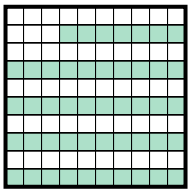 C 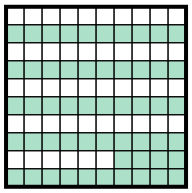 D 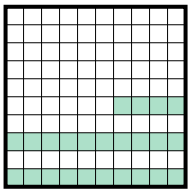

2) Which 10 × 1 grid is shaded to represent the decimal number that, when added to 0.5, results in a total of 1.00?

A 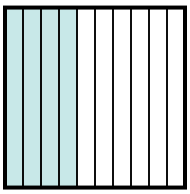 B 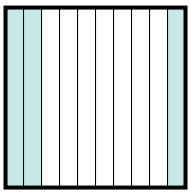 C 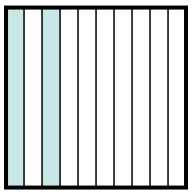 D 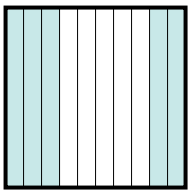

3) Which 10 × 1 grid is shaded to represent the decimal number that, when added to 0.1, results in a total of 1.00?

A 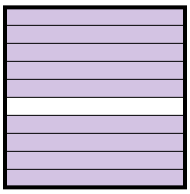 B 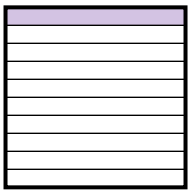 C 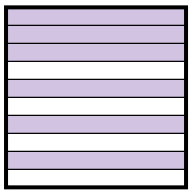 D 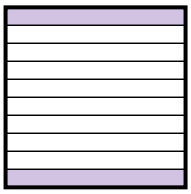

4) Which 10 × 10 grid is shaded to represent the decimal number that, when added to 0.63, results in a total of 1.00?

A 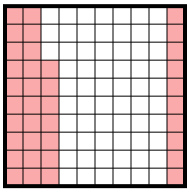 B 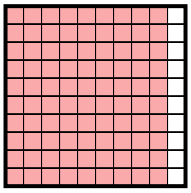 C 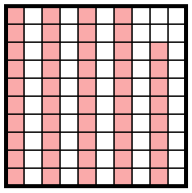 D 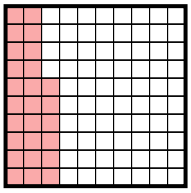

5) Which 10 × 1 grid is shaded to represent the decimal number that, when added to 0.3, results in a total of 1.00?

A 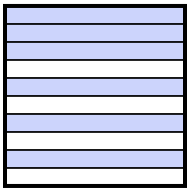 B 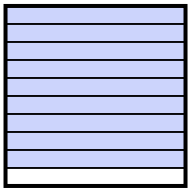 C 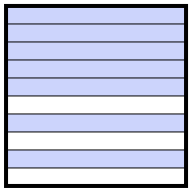 D 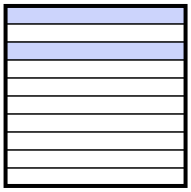

6) Which 10 × 10 grid is shaded to represent the decimal number that, when added to 0.75, results in a total of 1.00?

A 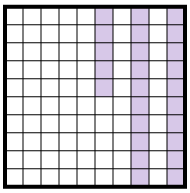 B 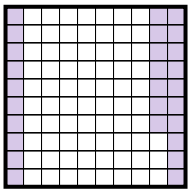 C 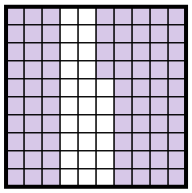 D 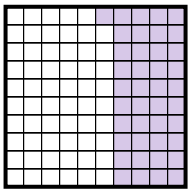

Answers

1. D
2. D
3. A
4. A
5. C
6. A

1-6	83	67	50	33	17	0